Name .....

Buying several

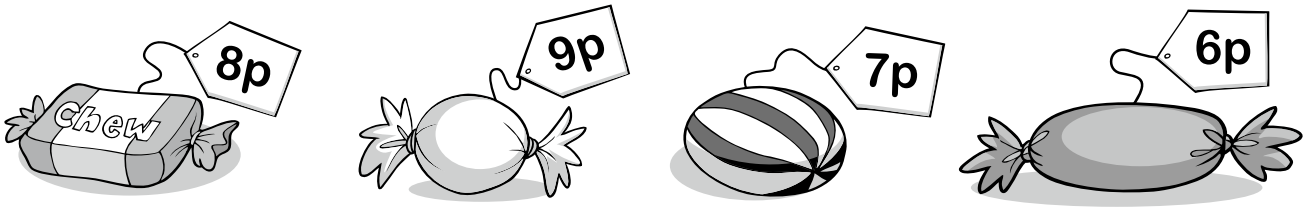

Write how much each set of sweets costs.

1.

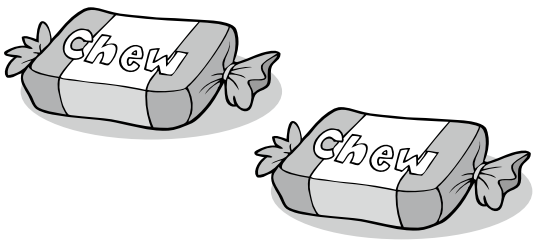

2 × 8p = 16p

2.

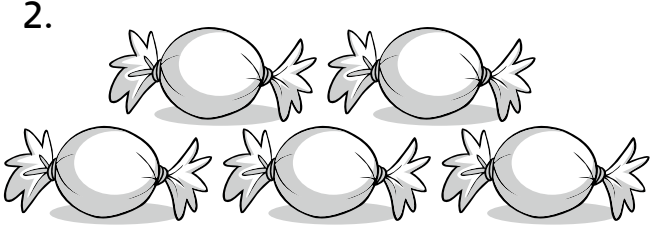

3.

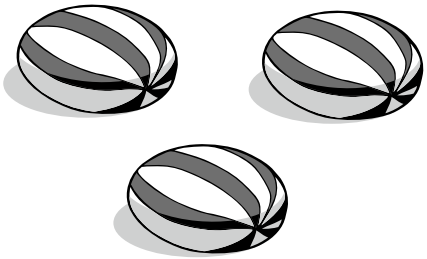

4.

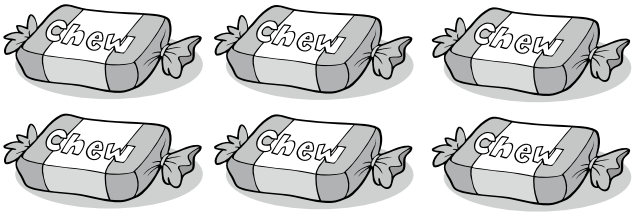

5.

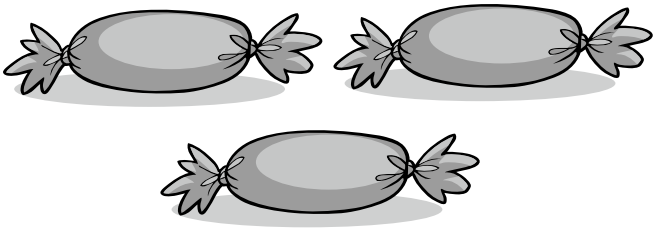

6.

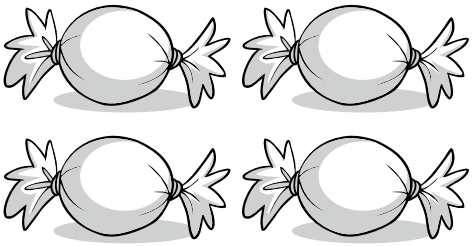

How much change from £1 would you get for each set of sweets?
Work out your answers on the back of this sheet.

I can pay for several of the same item and work out the change

Heinemann Active Maths First Level Beyond Number PPM © Pearson Education Limited 2011